Geometrical shapes

Color the shapes and know their names

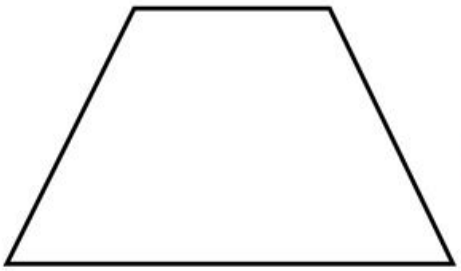

Trapezium has 4 sides

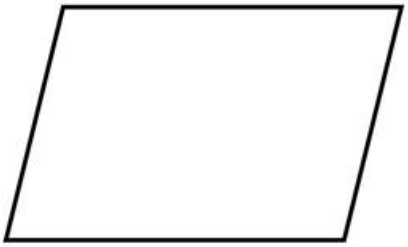

This is Parallelogram

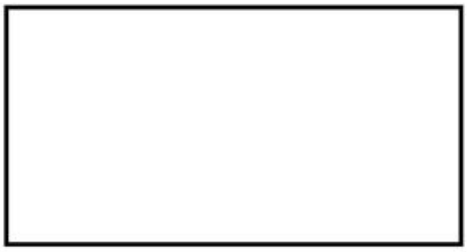

This is rectangle

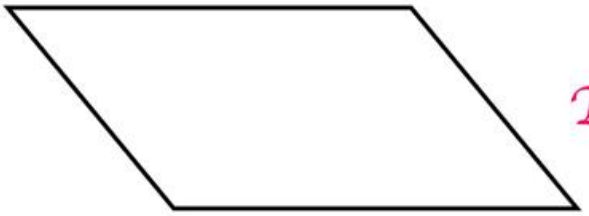

This is quadrilateral

Get more printables, worksheets, coloring pages, activities and student projects from www.StudyVillage.com