Draw the following diagrams using appropriate objects.

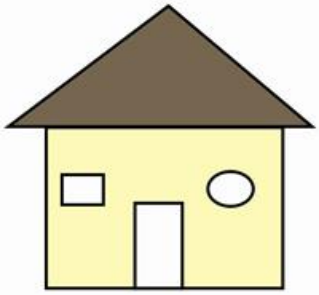

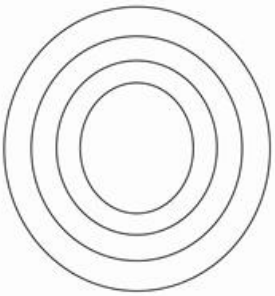

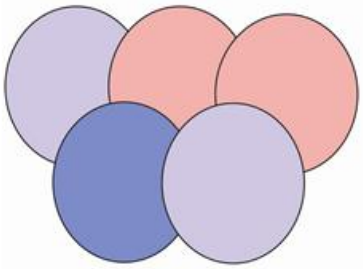

Number of circles in the given diagram is

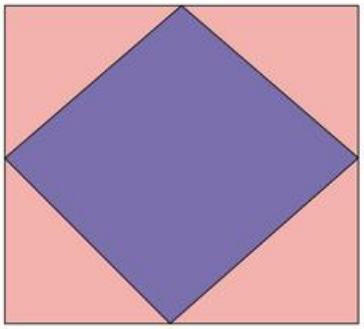

Number of triangles in the given diagram is

Number of squares in the given diagram is

Complete the squares by joining the dots.

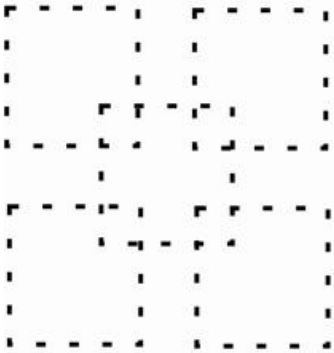

Number of squares in the given diagram is

Get more printables, worksheets, coloring pages, activities and student projects from www.StudyVillage.com