How many medians can a triangle have?

Write Medians of Triangle.

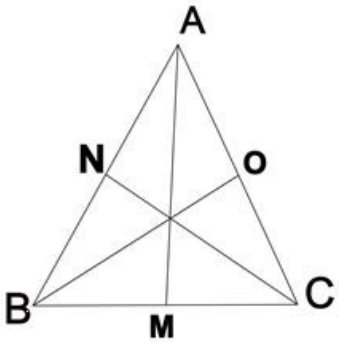

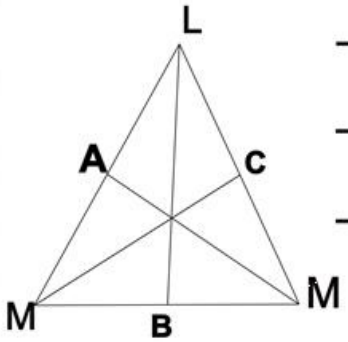

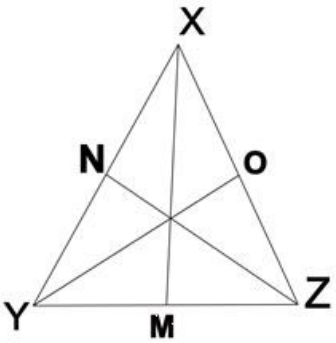

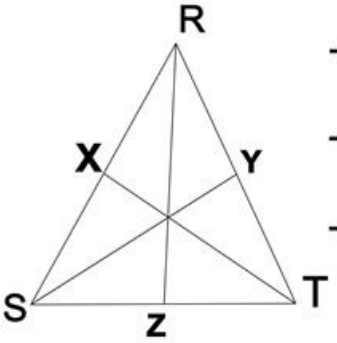

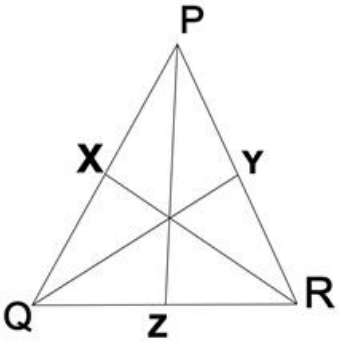

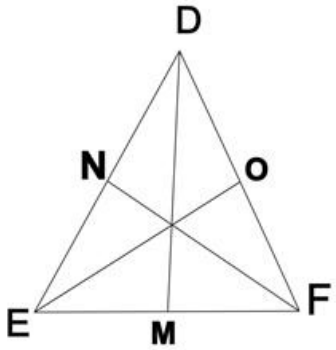

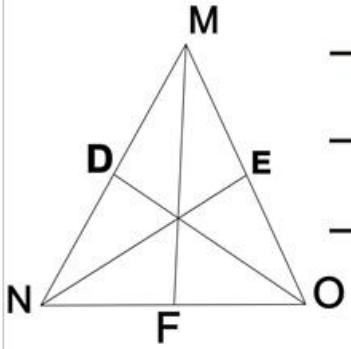

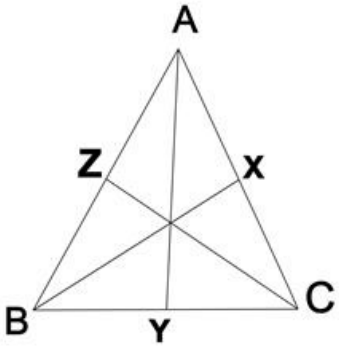

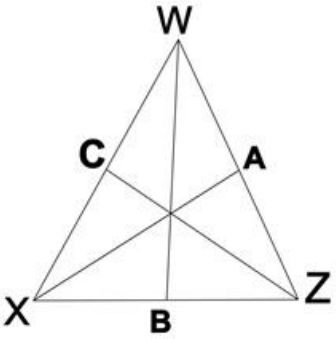

AM

BO

NC

Get more printables, worksheets, coloring pages, activities and student projects:
www.StudyVillage.com