Multiplication using 5. Refer the picture and multiply. Write the answer as shown in the table.

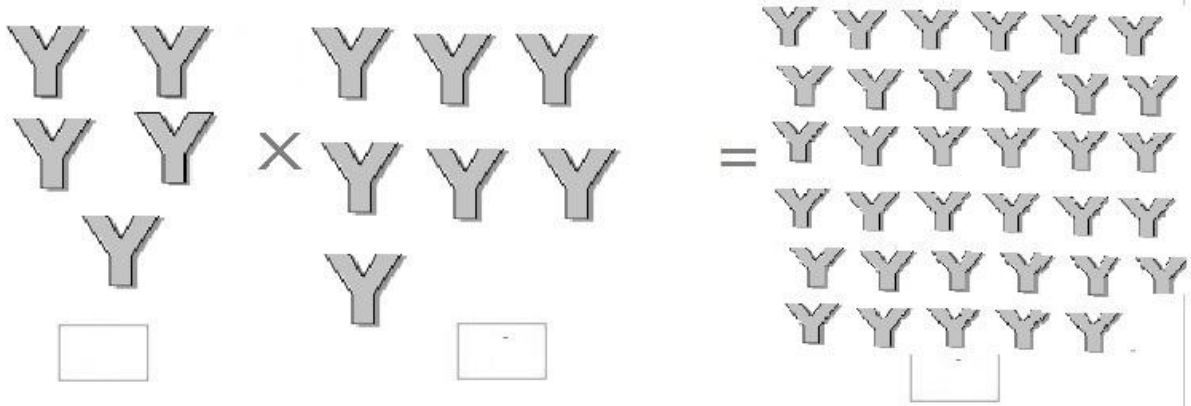

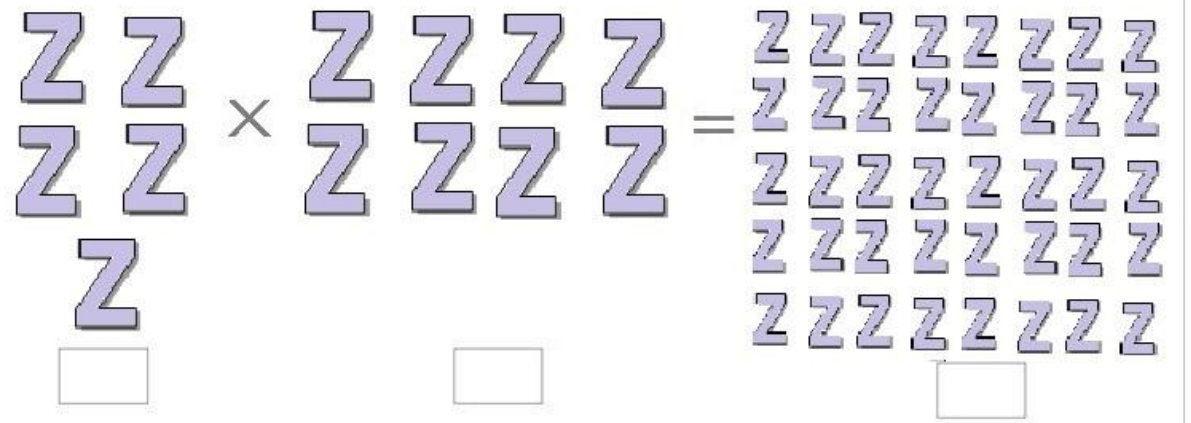

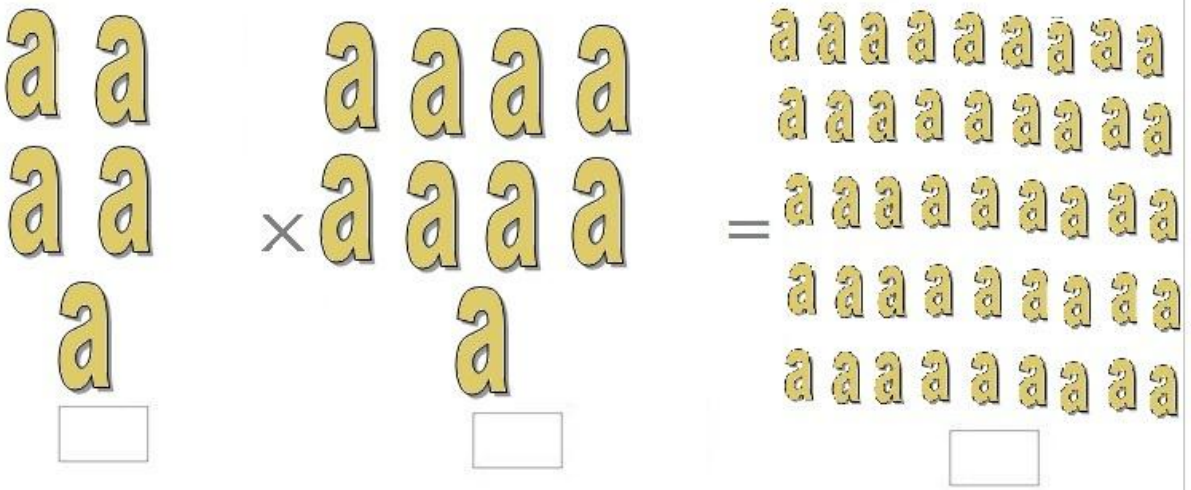

Name: _____ Date: _____

Get more printables, worksheets, coloring pages, activities and student projects:
www.StudyVillage.com