
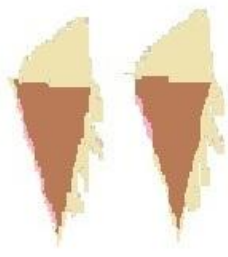
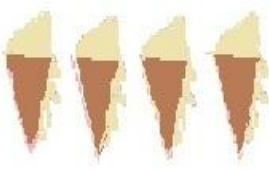
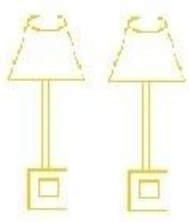

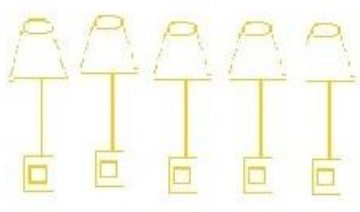

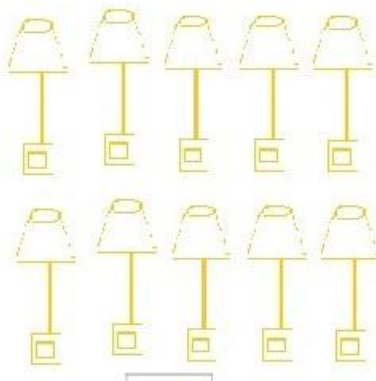




Multiplication using 2. Refer the picture and multiply. 

Write the answer as shown in the table.


 \times

 $=$

 \times

 $=$

 \times

 $=$


Name: _____

Date: _____